Class : 2 **Mathematics**

1.

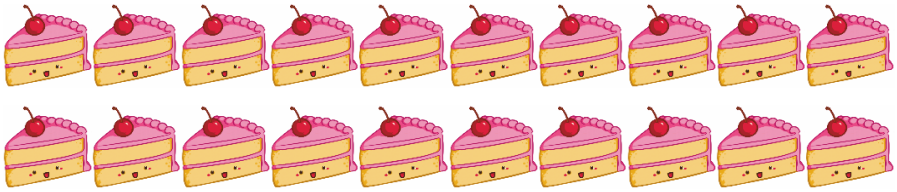

John shares 20 cakes equally with 4 friends. How many cakes does each person get ?

(A) 5 (B) 16

(C) 24 (D) 4

2.

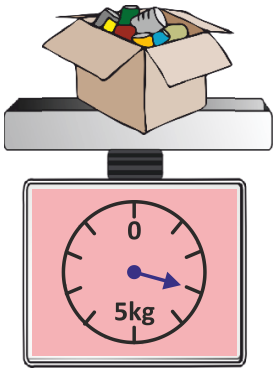

What is the mass of 3 such boxes ?

(A) 5 kg (B) 6 kg

(C) 3 kg (D) 9 kg

3. Which figure represents $\frac{1}{3}$ shaded ?

(A) 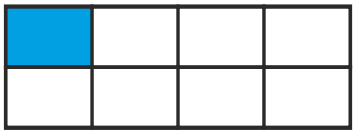

(B) 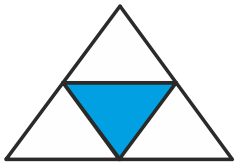

(C) 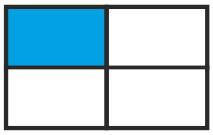

(D) 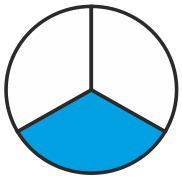

4.

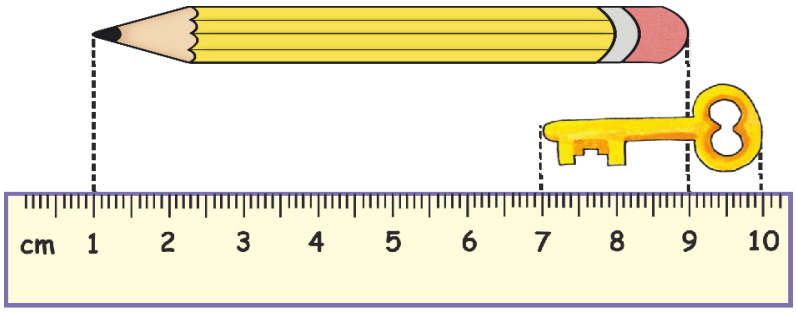

Study the diagram below carefully.

The length of the pencil is _____ longer than the length of the key.

(A) 9 cm (B) 10 cm

(C) 5 cm (D) 4 cm

5.

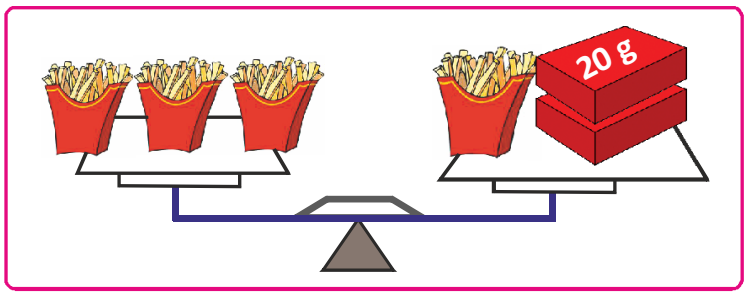

Observe the figure given.

What is the mass of a packet of French fries ?

(A) 20 g (B) 60 g (C) 80 g (D) 40 g

6. Which of these grow on creepers ?

(A) 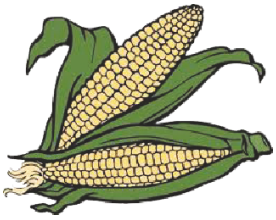

(B) 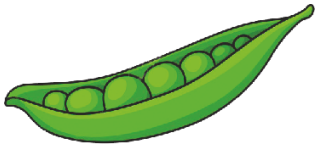

(C) 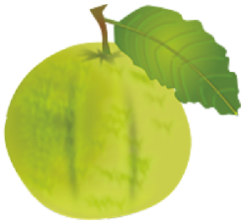

(D) 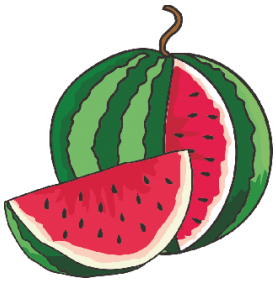

7.

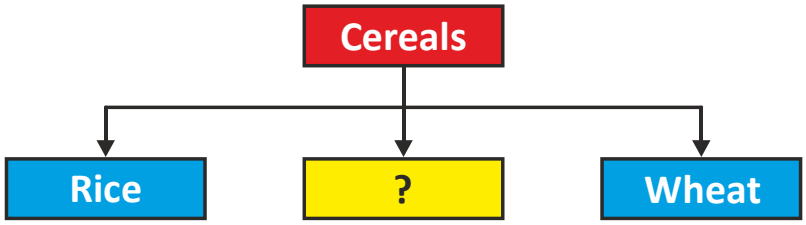

Which of the following options can correctly fill the empty box of the flowchart ?

(A) Beans (B) Pea

(C) Groundnut (D) Maize

8.

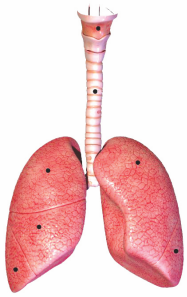

Which of the following systems does the organ given below belong to ?

(A) Circulatory system (B) Respiratory system

(C) Nervous system (D) Excretory system

9. Which of the following is the seed part of a plant ?

(A) 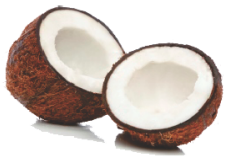

(B) 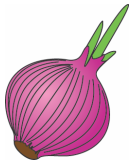

(C) 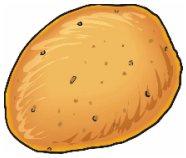

(D) 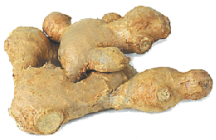

10.

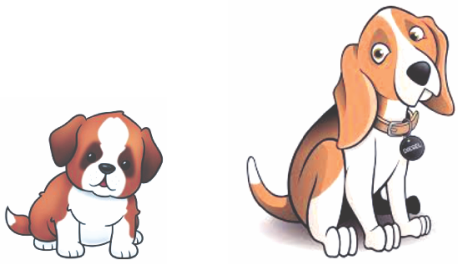

What does the given figure show ?

(A) Living things breathe (B) Living things move

(C) Living things grow (D) Living things need water