UNICUS OLYMPIADS

Sample Paper

(2020-21)

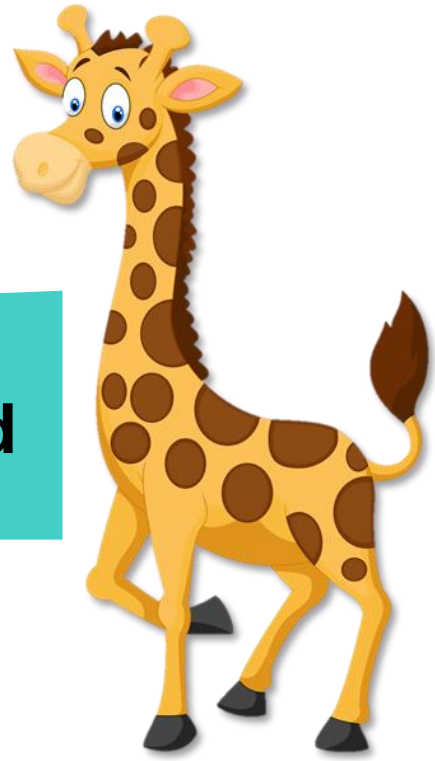

Class 3

Unicus Critical Thinking Olympiad

Section – Class* *Syllabus covered	Total Questions	Marks per Questions	Total Questions
Classic Section – Class 2	23	1	23
Classic Section – Class 1	7	1	7
Scholar Section – Class 2	7	2	14
Scholar Section – Class 1	3	2	6
Grand Total	**40**		**50**

1. Choose the odd one out:

a) 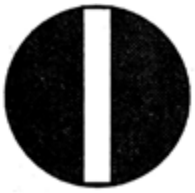

b) 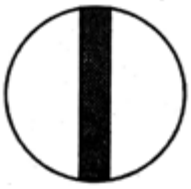

c) 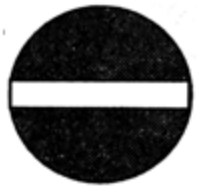

d) 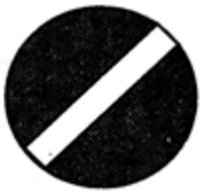

Correct Answer: b *1 Mark*

2.

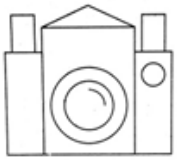

There are _____ rectangles and _____ circles in the following figure.

a) 6, 2
b) 7, 3
c) 4, 2
d) 5, 3

Correct Answer: d *1 Mark*

---

3. Which is the odd one out?

a) 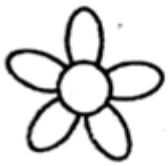

b) 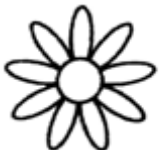

c) 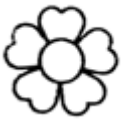

d) 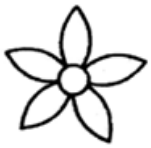

Correct Answer: b *1 Mark*

4. If January = 31, February = 28, then March = ?

a) 31
b) 30
c) 29
d) 27

Correct Answer: a *1 Mark*

5.

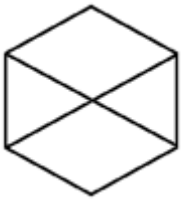

From the following options, select the one which is embedded in the question figure (size may differ) :

a) 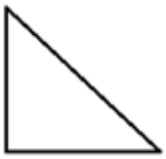

b) 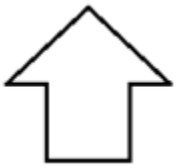

c) 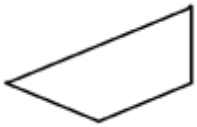

d) 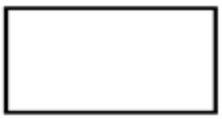

Correct Answer: c *1 Mark*

---

6. Three of given figures are identical in a certain way. Choose the one that is different from the rest:

a) 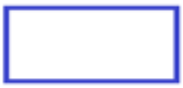

b) 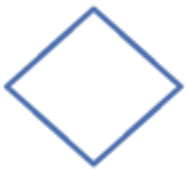

c) 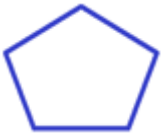

d) 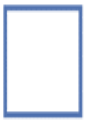

Correct Answer: c *1 Mark*

7.

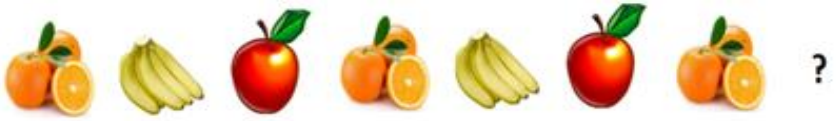

Find the next figure in the following pattern:

a) 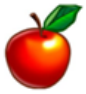

b) 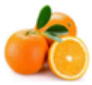

c) 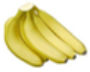

d) 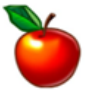

Correct Answer: c *1 Mark*

8.

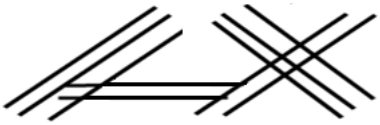

How many slanting lines are there in the given lines?

a) 10
b) 7
c) 9
d) 8

Correct Answer: a

1 Mark

---

9. A man starts from his house and walked straight for 10 m towards North and turned left and walked 25 m. He then turned right and walked 5 m and again turned right and walked 25 m. Which direction is he facing now?

a) North
b) East
c) South
d) West

Correct Answer: b *2 Marks*

---

10. Among the 10 students, Rekha stood 5th. If the sum of positions of Rekha and Ajit is 12, then how many students are standing after Ajit?

a) 8
b) 3
c) 7
d) 4

Correct Answer: b *2 Marks*